Name _____ Date _____

Asteroid, Comet, or Meteor?

Place an "X" in the appropriate boxes to indicate characteristics of asteroids, coments, and meteors.

	Asteroid 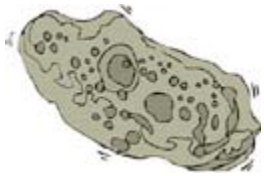	**Comet** 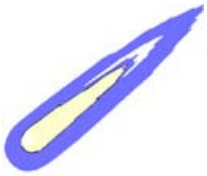	**Meteor** 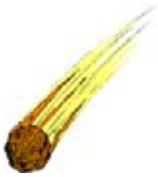
appears as a streak in the sky			
frozen ball of dust			
is visible in our sky			
made up of rock			
orbits the Sun			
orbits between Jupiter and Mars			
often called "Shooting Stars"			
usually burns up the Earth's atmosphere			

© Worksheet Library

Answer Key

	Asteroid 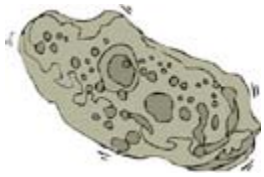	Comet 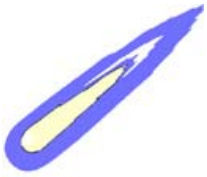	Meteor 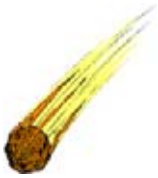
appears as a streak in the sky		X	X
frozen ball of dust		X	
is visible in our sky.	X	X	X
made up of rock	X		X
orbits the Sun	X	X	
orbits between Jupiter and Mars	X		
often called "Shooting Stars."			X
usually burns up the Earth's atmosphere			X

© Worksheet Library