Name _____ Date _____

Where Did the Bunny Leave the Eggs?
Picture Graphing Activity

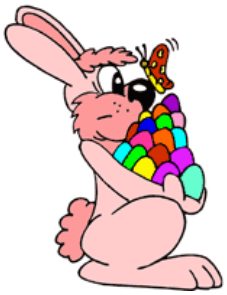

The Easter Bunny left us a bunch of different eggs! Add up how many of each color egg he left. Create a data table on the bottom of the page.

Blue: + + _____

Green: + _____

Pink: + + + _____

Purple: + + _____

Red: + _____

Total: _____

Blue	Green	Pink	Purple	Red	Total

Which color did the Easter Bunny **leave the most of?** _____

© Worksheet Library

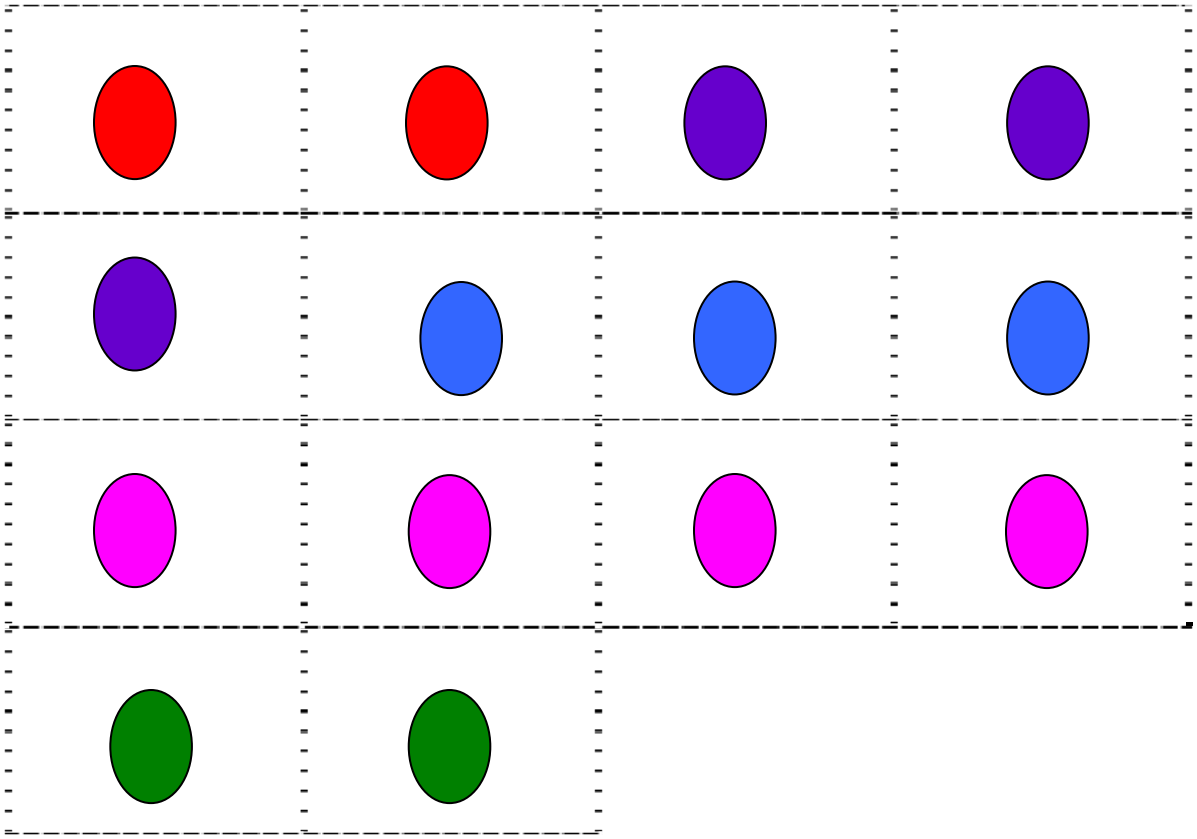

Cut out all the Easter Eggs. Get your paste ready too.

© Worksheet Library

Name _____ Date _____

Making an Easter Egg Picture Graph

Copy your data table from the graph activity and paste your eggs on the graph.

Monday	Tuesday	Wednesday	Thursday	Friday

Number of Eggs

4					
3					
2					
1					
0	Blue	Green	Pink	Purple	Red

Easter Egg Color

© Worksheet Library

Name _____ Date _____

Interpreting an Easter Egg Picture Graph

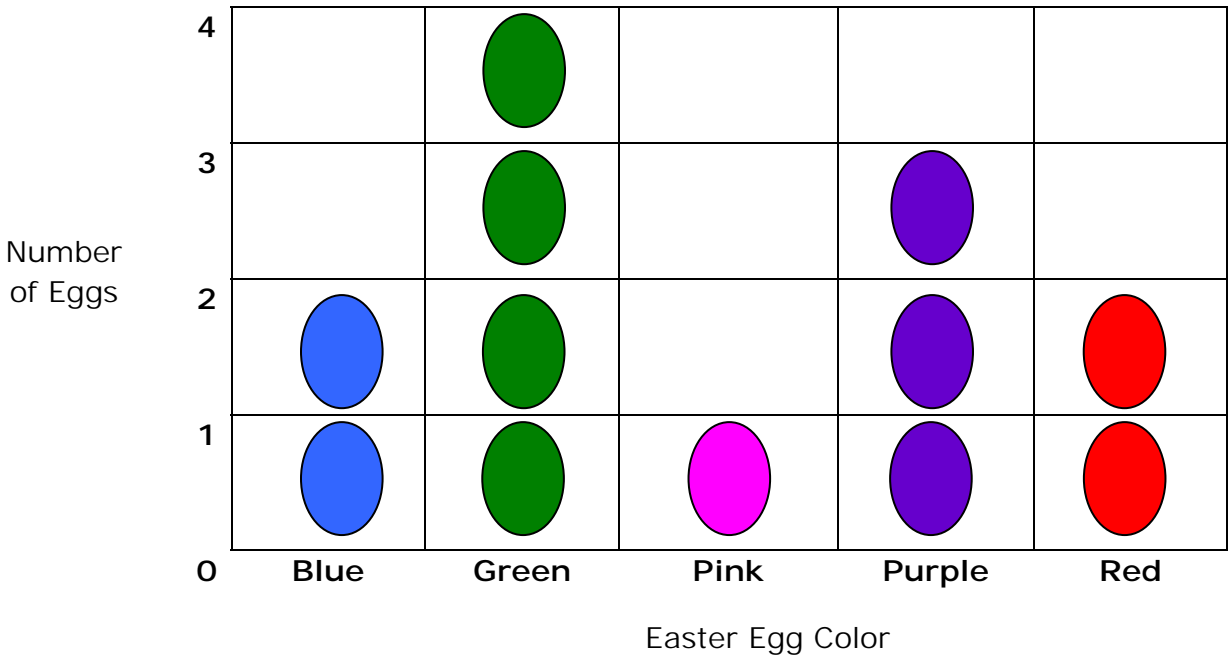

The graph below shows the colors of the different eggs the Easter bunny left. Answer the questions below.

1. Which color egg did the Easter Bunny **leave the most of**? _____

2. Which color egg did the Easter Bunny **leave the least of**? _____

3. How many **Purple eggs** did the Easter Bunny leave? _____

4. On which days did the Easter Bunny leave the **same number of eggs**?

_____ _____

© Worksheet Library

Answer Key

Where Did the Bunny Leave the Eggs?
Blue: 3
Green: 2
Pink: 4
Purple: 3
Red: 2
Total: 14
Data Chart: 3-2-4-3-2-14

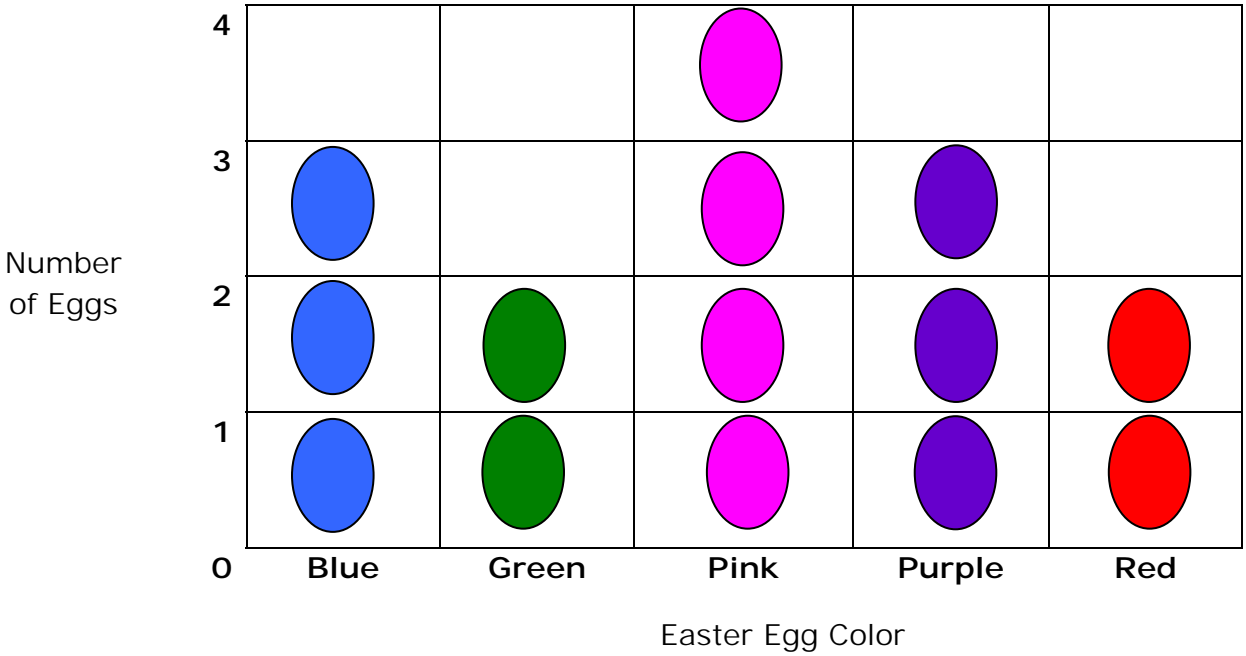

Making an Easter Egg Picture Graph
Data Chart: 3-2-4-3-2-14

Interpreting an Easter Egg Picture Grap
1. Green
2. Pink
3. 3
4. Blue & Red

© Worksheet Library